Puzzle A

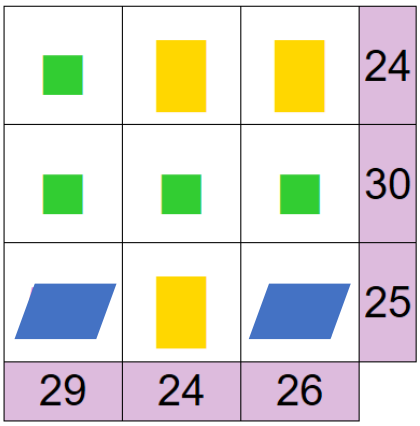

Work out the value of each shape:

Puzzle B

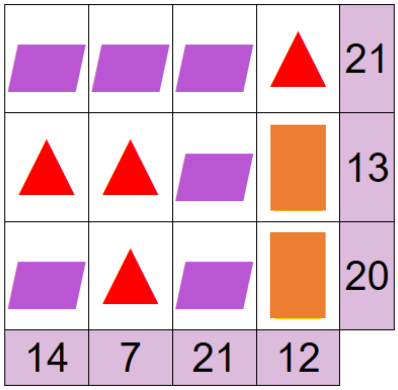

Work out the value of each shape:

Puzzle C

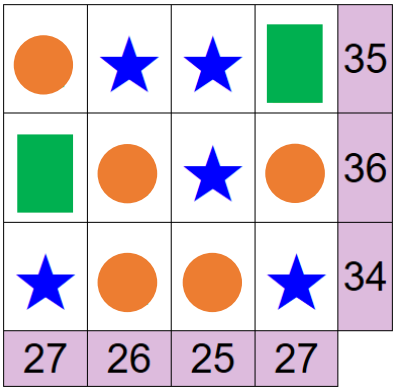

Work out the value of each shape:

This website was used to generate the puzzles.

The answers are on the next page.

Answers:

Puzzle A: Square = 10 Rectangle = 7 Parallelogram = 9

Puzzle B: Parallelogram = 7 Triangle = 0 Rectangle = 6

Puzzle C: Star = 8 Circle = 9 Rectangle = 10